Vierteln von Lebensmitteln

Viertle!

a)

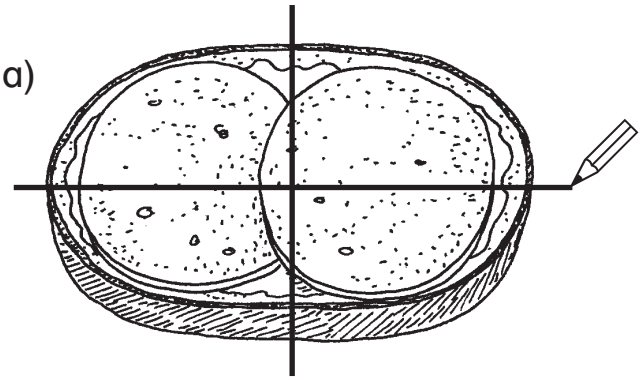

b)

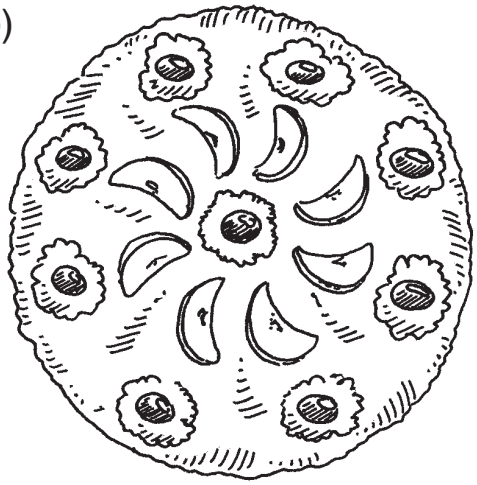

c)

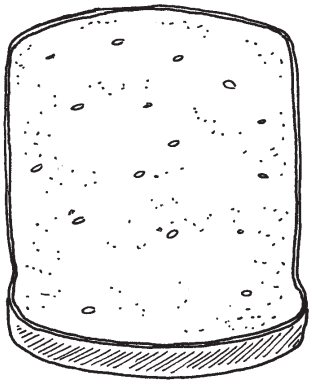

d)

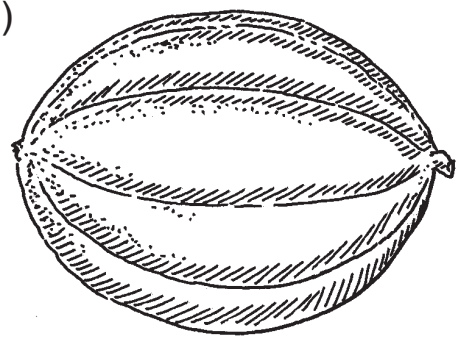

e)

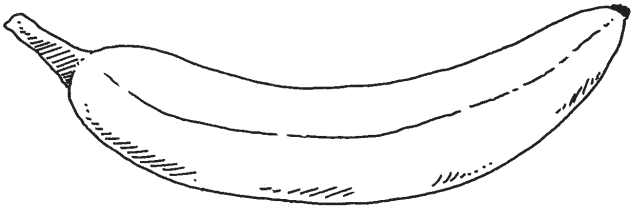

f)

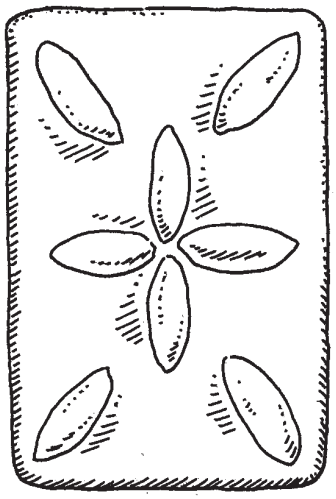

g)

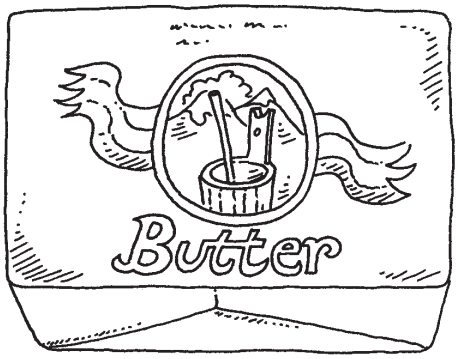

h)

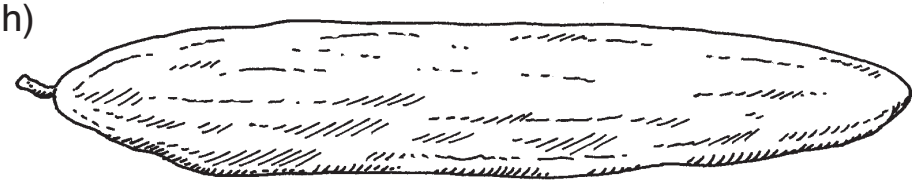

© Persen Verlag

Stammbrüche zeichnen – Vierecke

Teile die Vierecke in die angegebenen Bruchteile auf.
Male jeweils ein Teil an.

a)

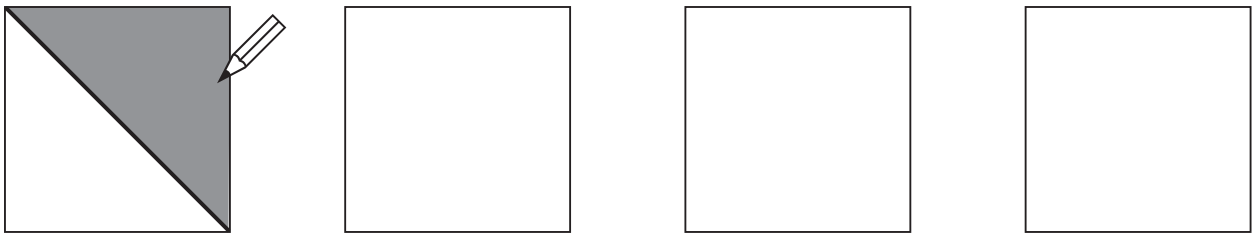

$\frac{1}{2}$ $\frac{1}{4}$ $\frac{1}{8}$ $\frac{1}{1}$

b)

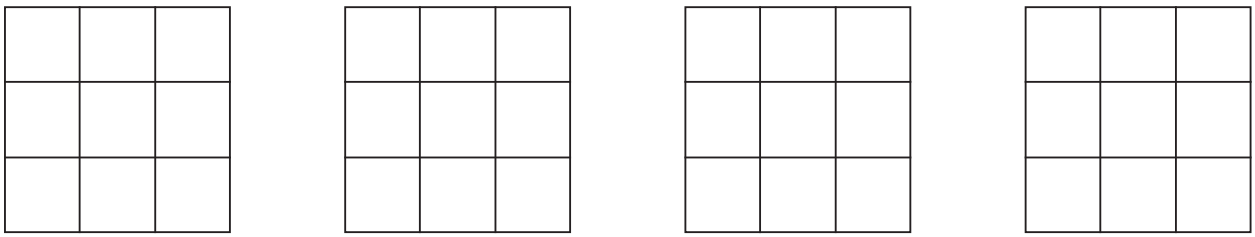

$\frac{1}{3}$ $\frac{1}{9}$ $\frac{1}{6}$ $\frac{1}{2}$

c)

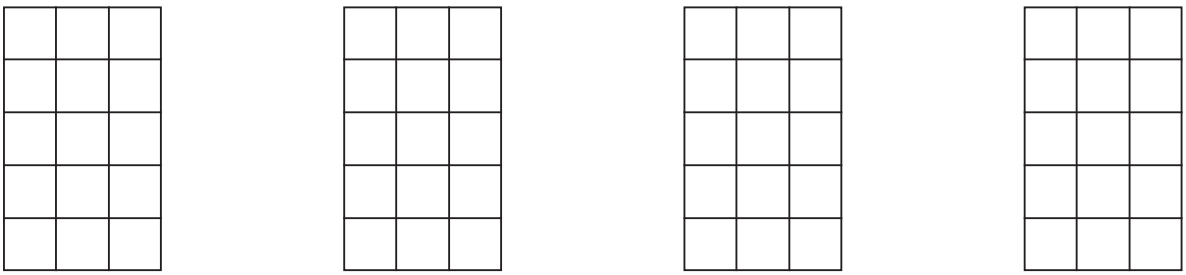

$\frac{1}{3}$ $\frac{1}{5}$ $\frac{1}{15}$ $\frac{1}{6}$

d)

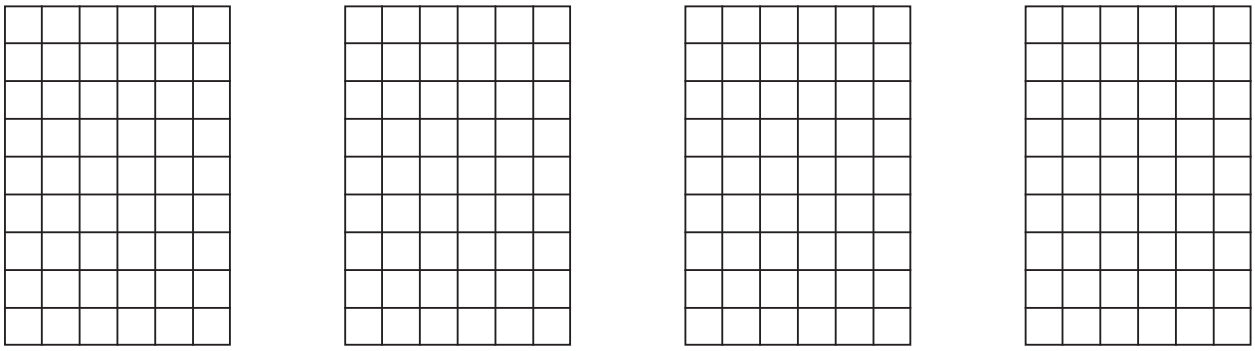

$\frac{1}{6}$ $\frac{1}{9}$ $\frac{1}{18}$ $\frac{1}{12}$

© Persen Verlag

Anteile – Flaschen

Gib den Anteil der vollen Flaschen an.

a)

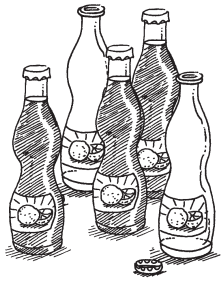

$\frac{3}{5}$

b)

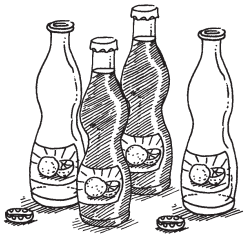

c)

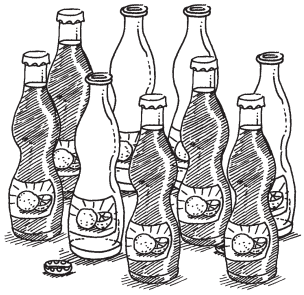

d)

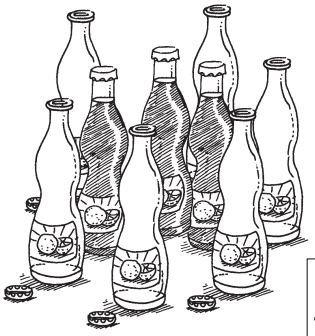

e)

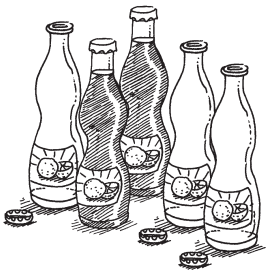

f)

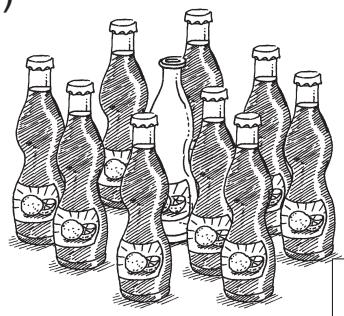

g)

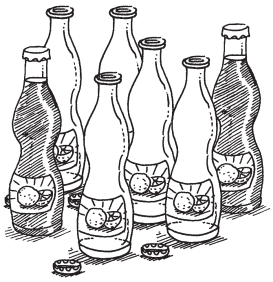

h)

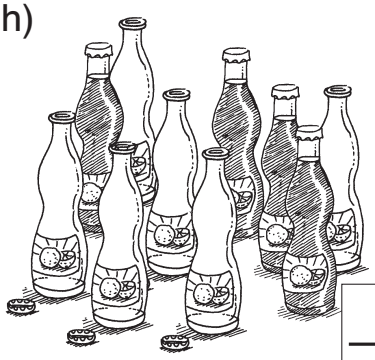

i)

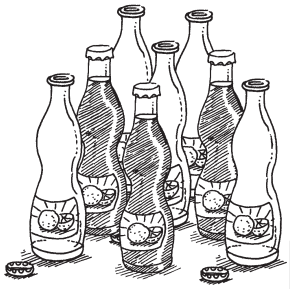

j)

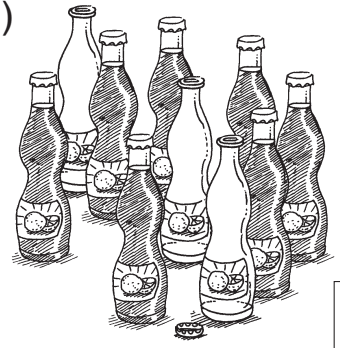

k)

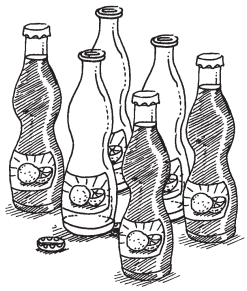

l)

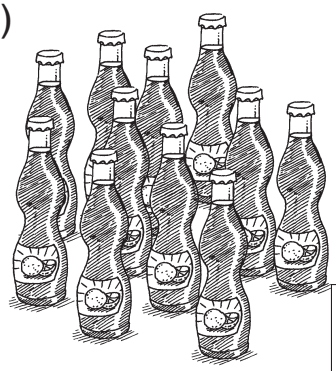

© Persen Verlag